Exercise 3: Shapes

1.

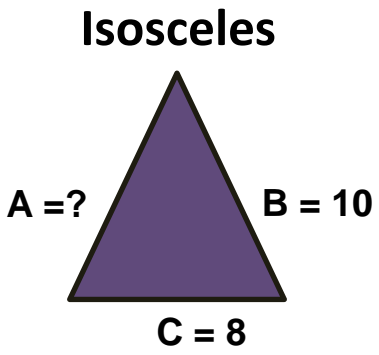

What is the length for side A?

2.

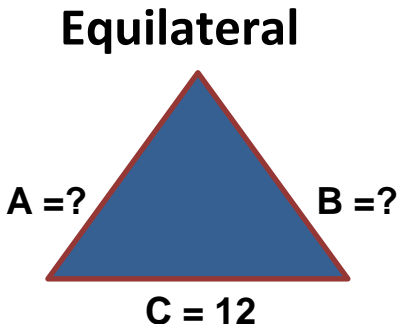

What is the length for side A and B?

3.

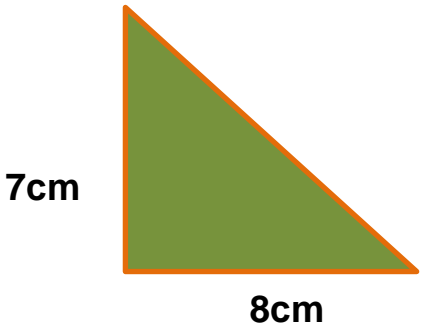

What is the area of the triangle?

4.

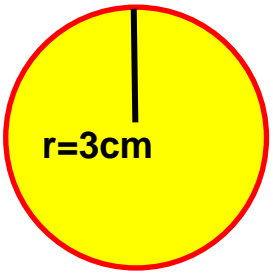

What is the area of the circle?

5.

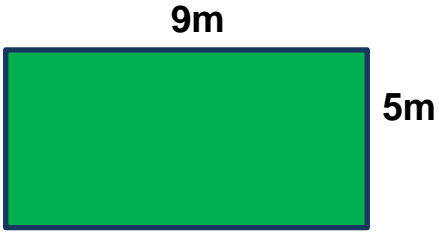

What is the area of the rectangle?

6.

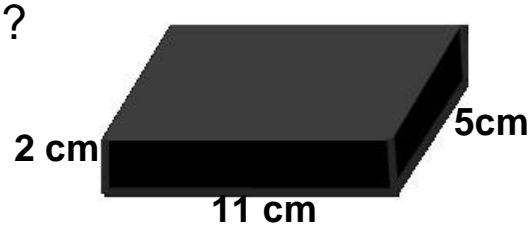

What is the volume of the cuboid?

7.

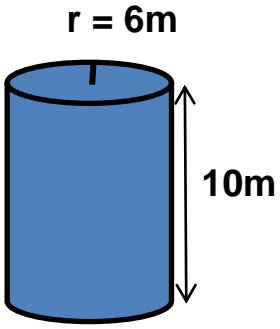

What is the volume of the cylinder?